UNIVERSITY OF CAMBRIDGE INTERNATIONAL EXAMINATIONS
General Certificate of Education Ordinary Level

GEOGRAPHY **2217/13**

Paper 1 **May/June 2012**

INSERT

1 hour 45 minutes

READ THESE INSTRUCTIONS FIRST

This Insert contains Photographs A and B for Question 2, Photographs C and D for Question 3, Fig. 5 for Question 4 and Photograph E for Question 5.

This document consists of **5** printed pages and **3** blank pages.

DC (NF/JG) 56901/1
© UCLES 2012

UNIVERSITY of CAMBRIDGE
International Examinations

Photograph A for Question 2

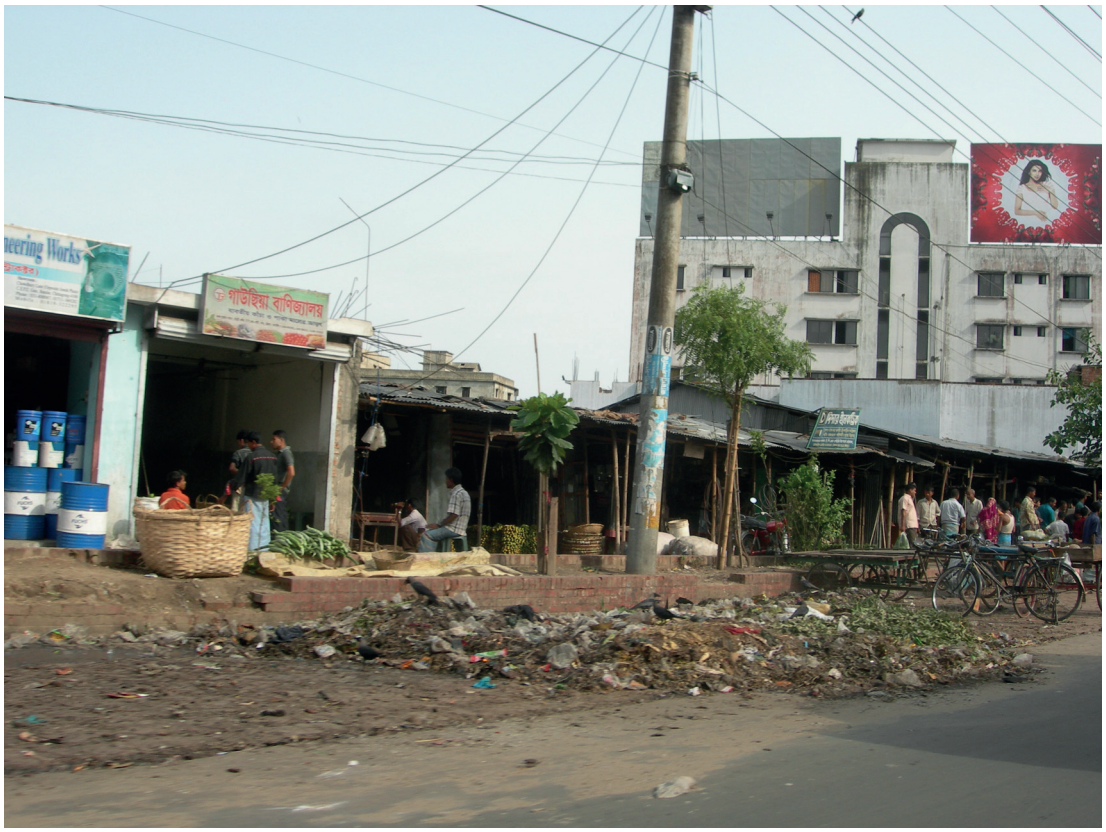

Photograph B for Question 2

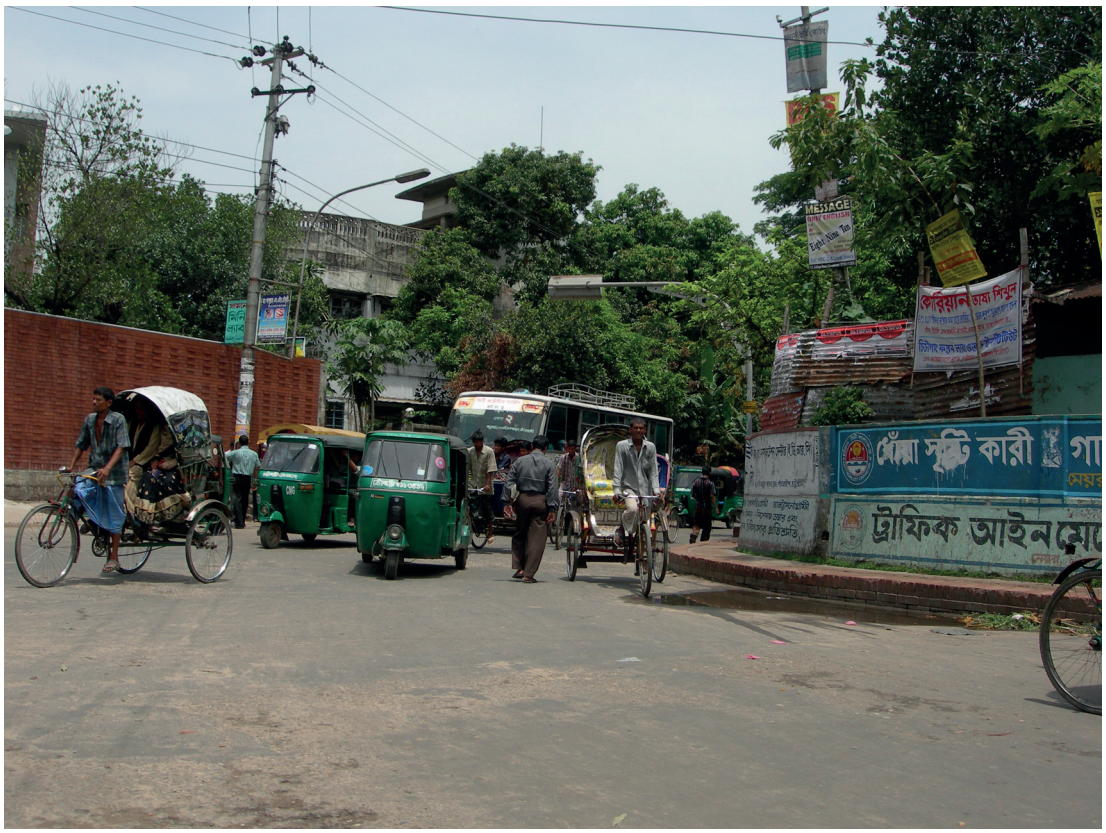

Photograph C for Question 3

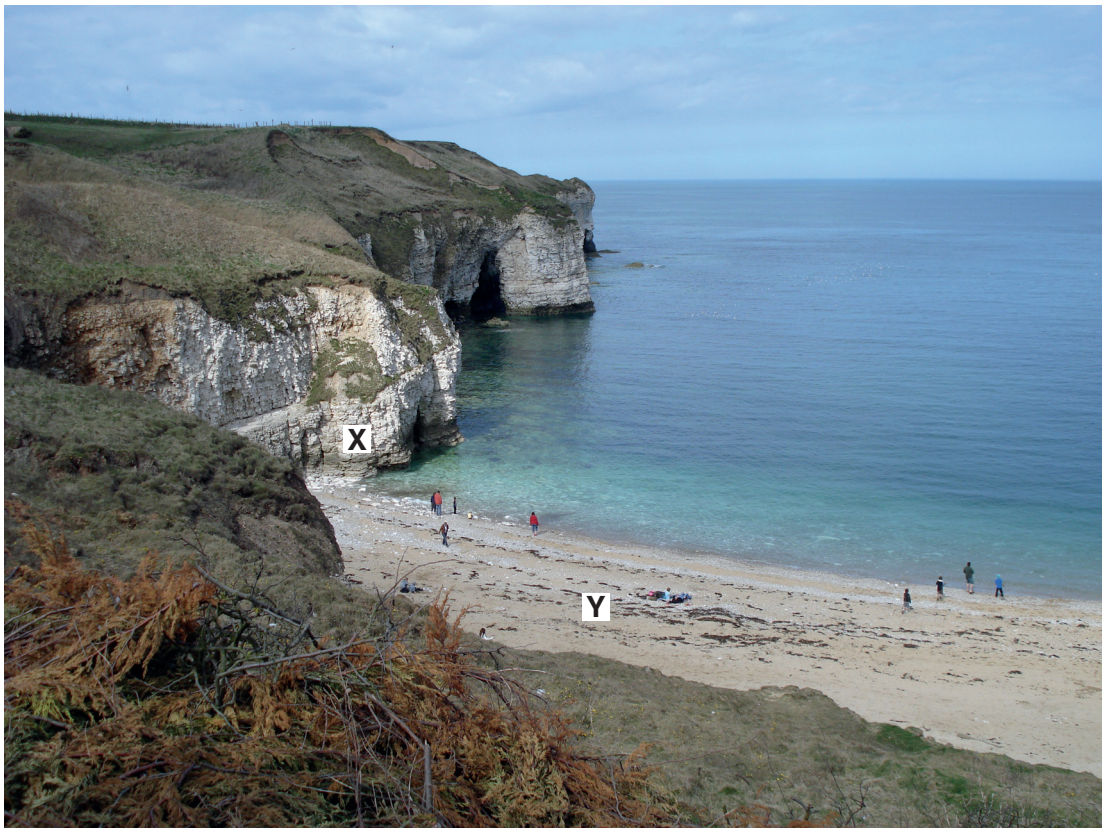

Photograph D for Question 3

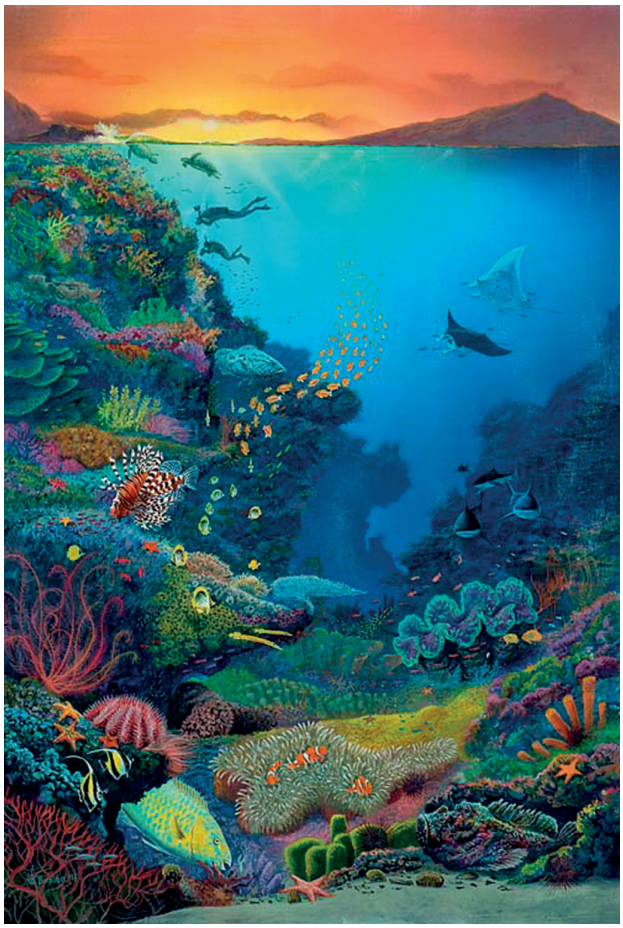

© UCLES 2012

Fig. 5 for Question 4

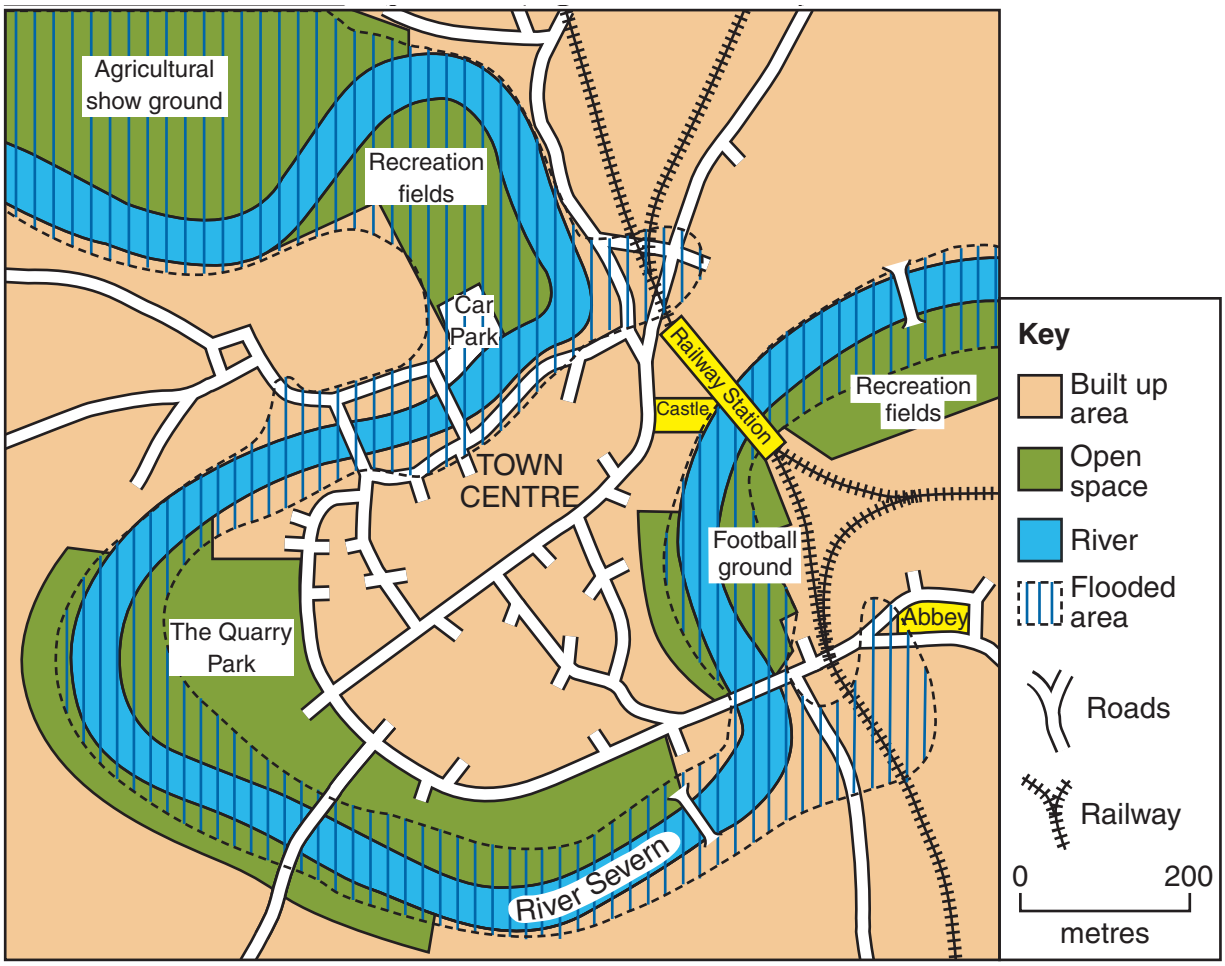

Photograph E for Question 5

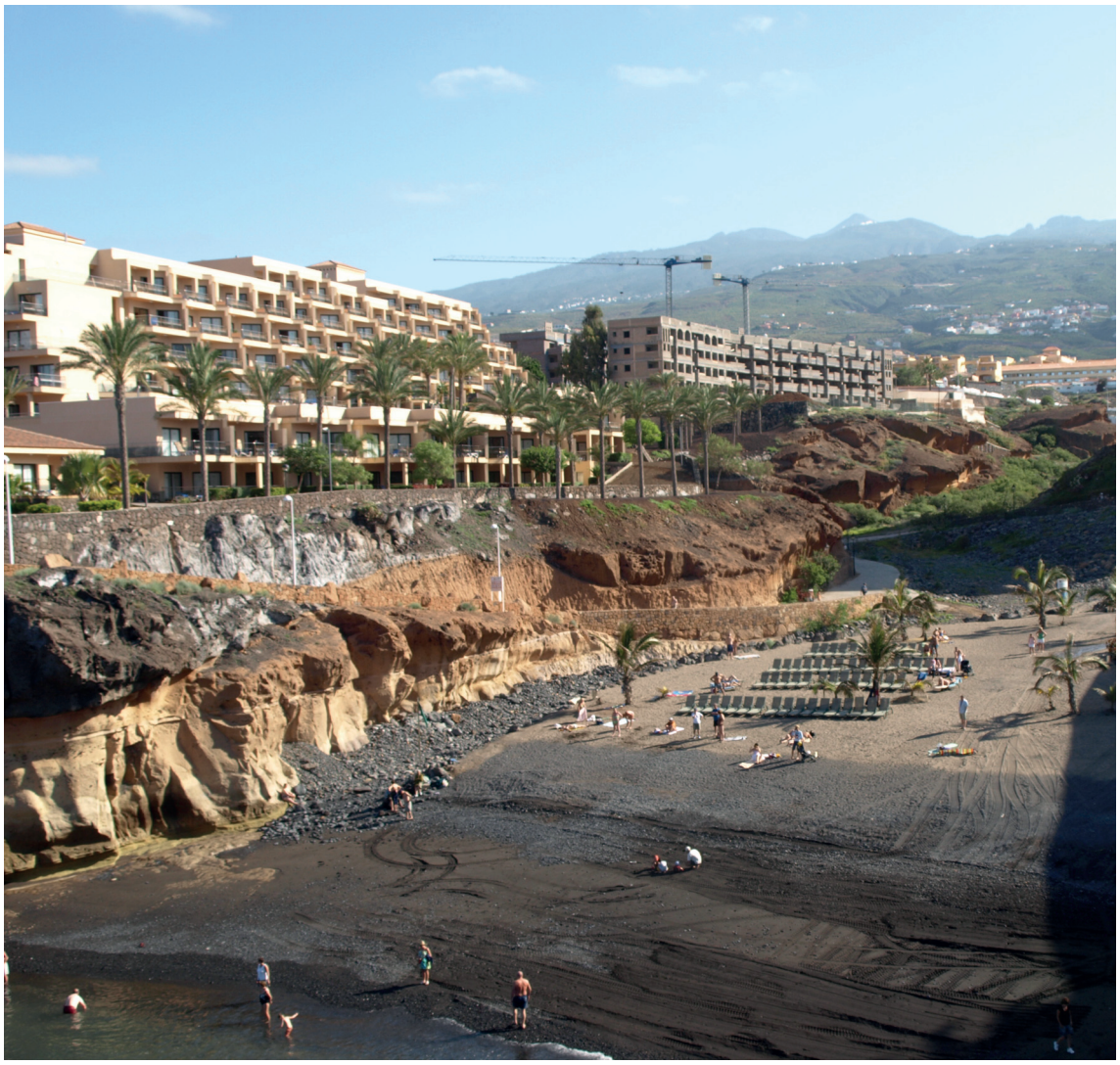

© UCLES 2012

BLANK PAGE

© UCLES 2012

BLANK PAGE

© UCLES 2012

BLANK PAGE

University of Cambridge International Examinations is part of the Cambridge Assessment Group. Cambridge Assessment is the brand name of University of Cambridge Local Examinations Syndicate (UCLES), which is itself a department of the University of Cambridge.

© UCLES 2012