UNIVERSITY OF CAMBRIDGE INTERNATIONAL EXAMINATIONS
General Certificate of Education Ordinary Level

**GEOGRAPHY** **2217/22**

Paper 2 **May/June 2011**

INSERT

**2 hours 15 minutes**

**READ THESE INSTRUCTIONS FIRST**

This Insert contains Figs 10 and 11, Photograph A and Table 2 for Question 7, and Fig. 13 and Table 3 for Question 8.

The Insert is **not** required by the Examiner.

This document consists of **5** printed pages and **3** blank pages.

DC (SM/DJ) 32048/4
© UCLES 2011

UNIVERSITY of CAMBRIDGE
International Examinations

**Fig. 10 for Question 7**

**The three investigation areas**

**Area A** was near a stream and had a road and a footpath leading to it so it was visited by more people than areas B and C. The area contained picnic tables, a car park and public toilets.

**Area B** had been deforested for a coffee plantation, but trees were later replanted in some of the area. The rest had been left without trees. A dirt road went through the area.

**Area C** was an area of natural rainforest which was more inaccessible than areas A and B because there was no path or road leading to it.

**Fig. 11 for Question 7**

**Equipment used to measure infiltration time**

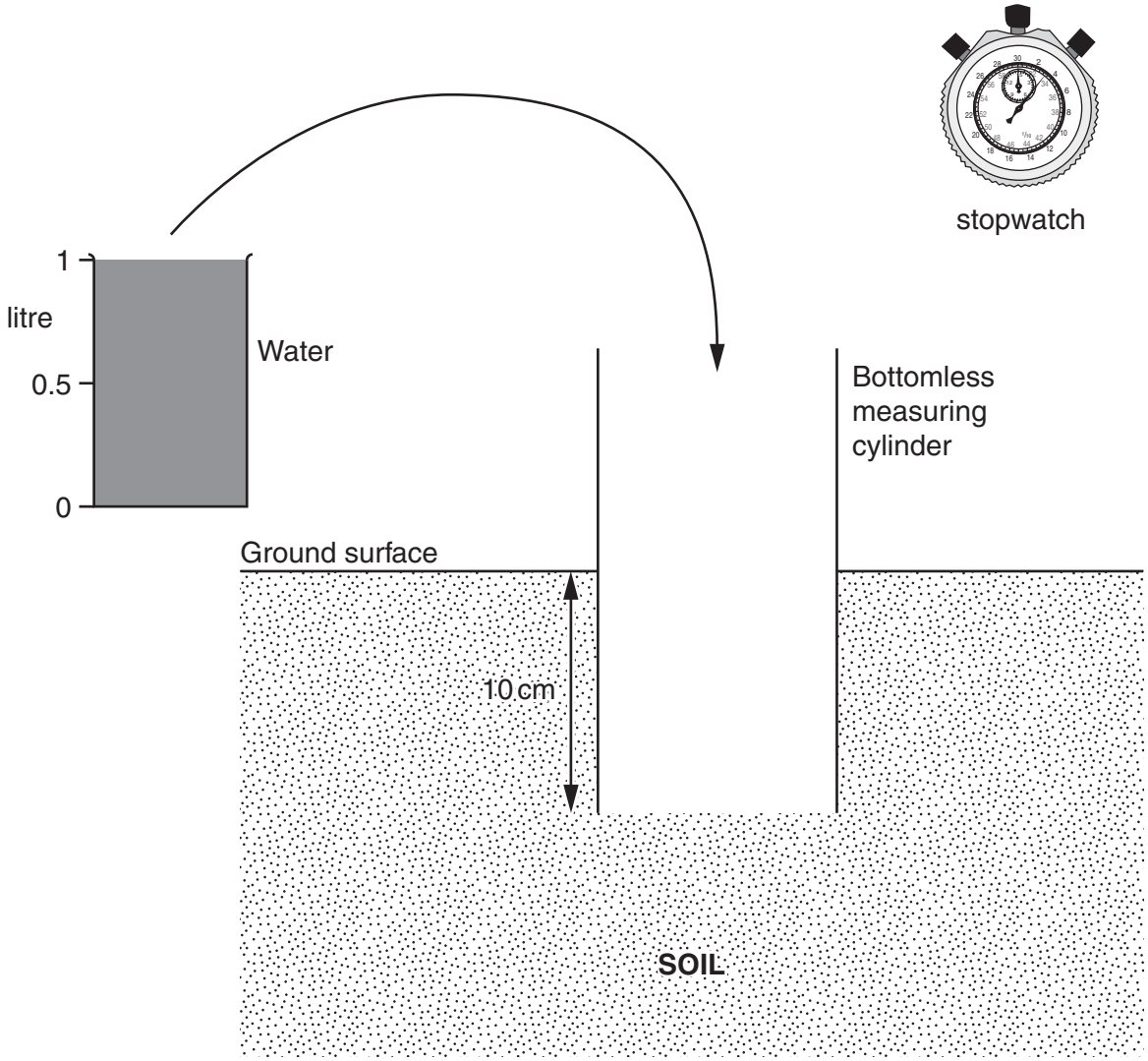

**Photograph A for Question 7**

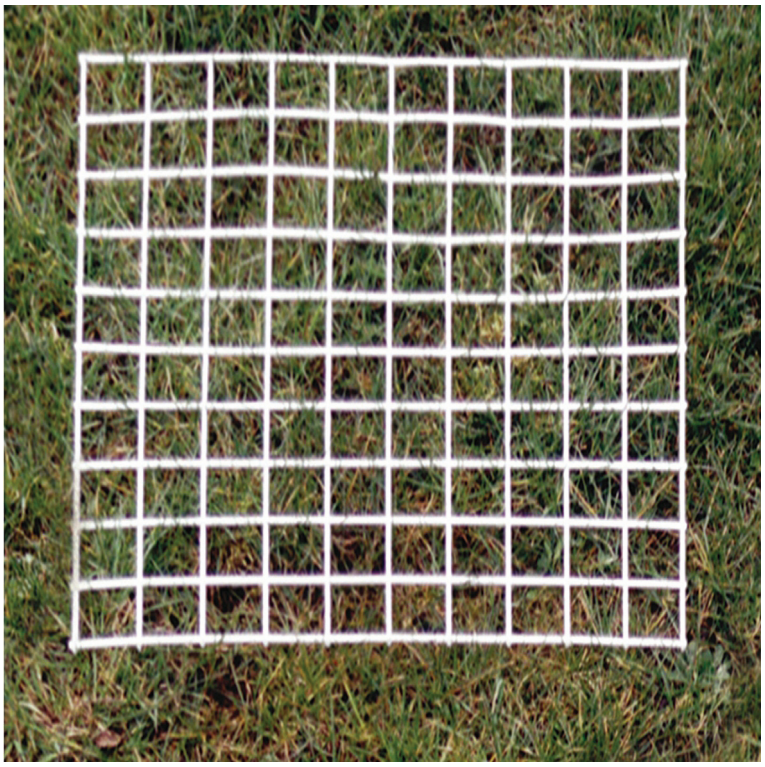

**Table 2 for Question 7**

**Results of investigation**

| **Area A** | Site 1 | Site 2 | Site 3 | Site 4 | Site 5 | Average |
|---|---|---|---|---|---|---|
| Infiltration time (seconds) | 36 | 40 | 58 | 50 | 44 | 45.6 |
| Number of vegetation types | 2 | 1 | 2 | 3 | 3 | |
| Percentage of vegetation cover | 36 | 20 | 8 | 38 | 19 | 24.2 |
| Percentage of bare ground | 64 | 80 | 92 | 62 | 81 | 75.8 |
| | | | | | | |
| **Area B** | Site 1 | Site 2 | Site 3 | Site 4 | Site 5 | |
| Infiltration time (seconds) | 25 | 35 | 21 | 48 | 52 | |
| Number of vegetation types | 4 | 2 | 3 | 1 | 1 | |
| Percentage of vegetation cover | 65 | 48 | 70 | 28 | 12 | 44.6 |
| Percentage of bare ground | 35 | 52 | 30 | 72 | 88 | 55.4 |
| | | | | | | |
| **Area C** | Site 1 | Site 2 | Site 3 | Site 4 | Site 5 | |
| Infiltration time (seconds) | 20 | 30 | 25 | 20 | 28 | 24.6 |
| Number of vegetation types | 4 | 3 | 5 | 3 | 3 | |
| Percentage of vegetation cover | 72 | 68 | 80 | 57 | 65 | 68.4 |
| Percentage of bare ground | 28 | 32 | 20 | 43 | 35 | 31.6 |

© UCLES 2011

**Fig. 13 for Question 8**

**Sphere of Influence questionnaire**

I am doing a survey as part of my Geography coursework. Please will you answer the following questions?

1. How far have you travelled to get to the shops today?

2. How did you travel to the shops today?

Thank you

© UCLES 2011

**Table 3 for Question 8**

**Results of Question 1 in Questionnaire**
How far have you travelled to get to the shops today?

## CBD

| Distance travelled (km) | 0.5 | 1 | 2 | 3 | 4 | 5 | 6 | 7 | 8 | 9 | 10 | 11 | 12 | 13 | 14 | 15 | 16 | 17 | 18 | 19 | 20 | 21 | 22 | 23 | 24 | 25 | 26 | 27 | 28 | 29 | 30 | Average distance (km) |
|---|---|---|---|---|---|---|---|---|---|---|---|---|---|---|---|---|---|---|---|---|---|---|---|---|---|---|---|---|---|---|---|---|
| Number of shoppers | 0 | 2 | 1 | 1 | 2 | 1 | 3 | 1 | 4 | 1 | 0 | 1 | 1 | 0 | 1 | 2 | 1 | 1 | 0 | 1 | 0 | 2 | 0 | 0 | 0 | 0 | 0 | 1 | 0 | 1 | 2 | 363/30 = **12.1** |

## Secondary Shopping Centre

| Distance travelled (km) | 0.5 | 1 | 2 | 3 | 4 | 5 | 6 | 7 | 8 | 9 | 10 | 11 | 12 | 13 | 14 | 15 | 16 | 17 | 18 | 19 | 20 | 21 | 22 | 23 | 24 | 25 | 26 | 27 | 28 | 29 | 30 | Average distance (km) |
|---|---|---|---|---|---|---|---|---|---|---|---|---|---|---|---|---|---|---|---|---|---|---|---|---|---|---|---|---|---|---|---|---|
| Number of shoppers | 0 | 8 | 10 | 6 | 2 | 1 | 1 | 1 | 0 | 0 | 1 | 0 | 0 | 0 | 0 | 0 | 0 | 0 | 0 | 0 | 0 | 0 | 0 | 0 | 0 | 0 | 0 | 0 | 0 | 0 | 0 | 82/30 = **2.7** |

## Neighbourhood (Suburban) Shopping Centre

| Distance travelled (km) | 0.5 | 1 | 2 | 3 | 4 | 5 | 6 | 7 | 8 | 9 | 10 | 11 | 12 | 13 | 14 | 15 | 16 | 17 | 18 | 19 | 20 | 21 | 22 | 23 | 24 | 25 | 26 | 27 | 28 | 29 | 30 | Average distance (km) |
|---|---|---|---|---|---|---|---|---|---|---|---|---|---|---|---|---|---|---|---|---|---|---|---|---|---|---|---|---|---|---|---|---|
| Number of shoppers | 4 | 17 | 4 | 2 | 2 | 1 | 0 | 0 | 0 | 0 | 0 | 0 | 0 | 0 | 0 | 0 | 0 | 0 | 0 | 0 | 0 | 0 | 0 | 0 | 0 | 0 | 0 | 0 | 0 | 0 | 0 | |

© UCLES 2011

**BLANK PAGE**

© UCLES 2011

**BLANK PAGE**

**BLANK PAGE**

Permission to reproduce items where third-party owned material protected by copyright is included has been sought and cleared where possible. Every reasonable effort has been made by the publisher (UCLES) to trace copyright holders, but if any items requiring clearance have unwittingly been included, the publisher will be pleased to make amends at the earliest possible opportunity.

University of Cambridge International Examinations is part of the Cambridge Assessment Group. Cambridge Assessment is the brand name of University of Cambridge Local Examinations Syndicate (UCLES), which is itself a department of the University of Cambridge.

© UCLES 2011