UNIVERSITY OF CAMBRIDGE INTERNATIONAL EXAMINATIONS
General Certificate of Education Ordinary Level

GEOGRAPHY **2217/22**

Paper 2 **May/June 2010**

INSERT

2 hours 15 minutes

READ THESE INSTRUCTIONS FIRST

This Insert contains Photographs A and B for Question 3, Fig. 7 for Question 7 and Figs 11, 12 and 13 for Question 8.

The Insert is **not** required by the Examiner.

This document consists of **6** printed pages and **2** blank pages.

DC (LEO/CGW) 22997/4
© UCLES 2010

UNIVERSITY of CAMBRIDGE
International Examinations

Photograph A for Question 3

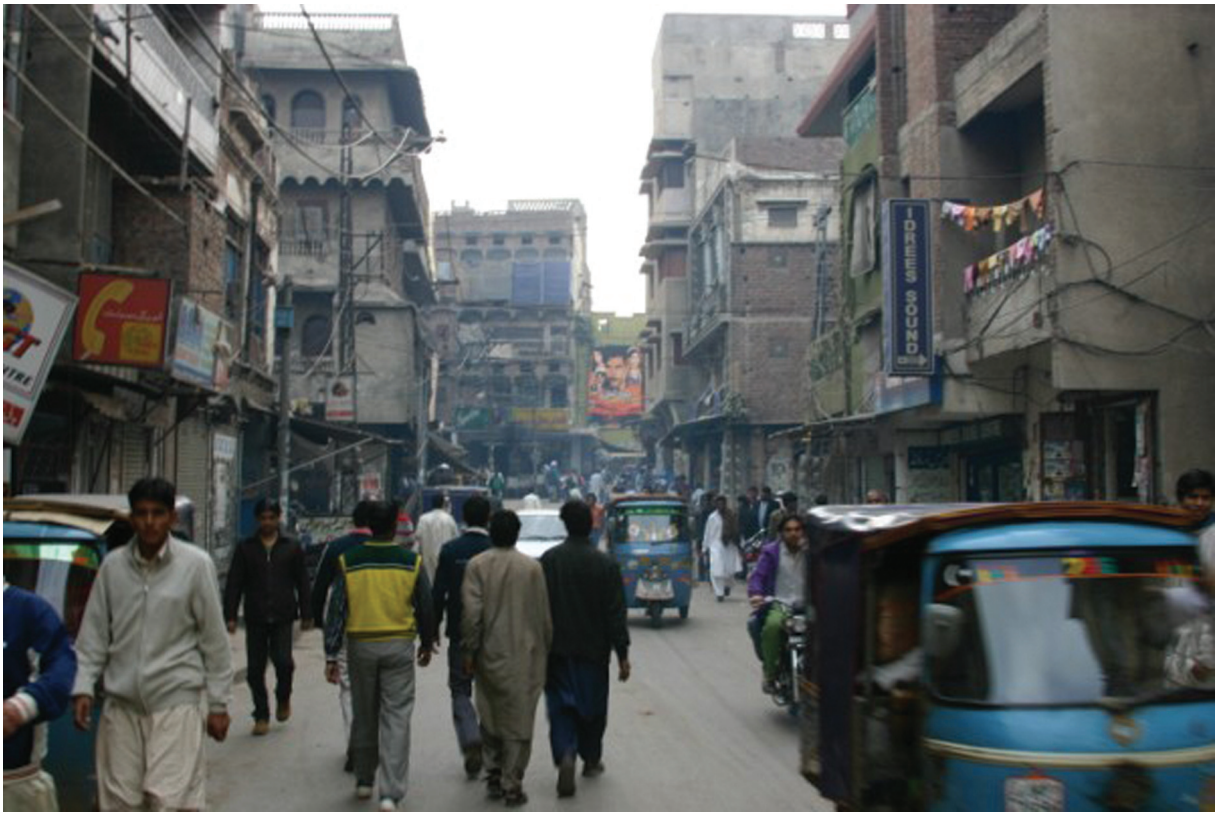

© UCLES 2010

Photograph B for Question 3

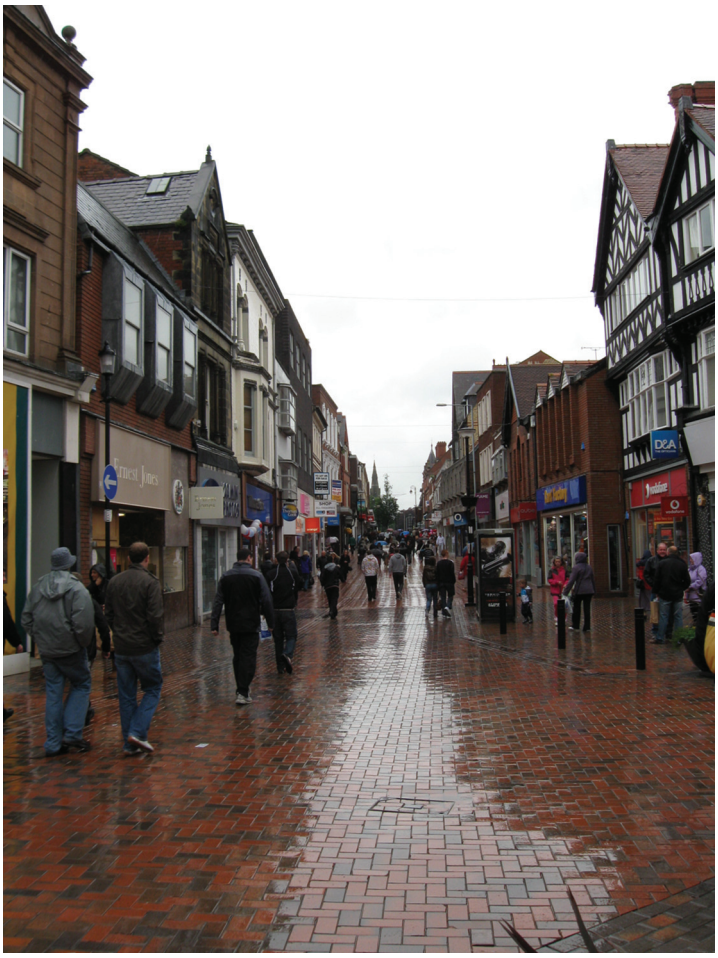

Fig. 7 for Question 7

Resident Questionnaire

Questionnaire

Resident Number 6

Age group	Under 15		15 – 30	
	31 – 60	✓	Over 60	
Gender	Male	✓	Female	

Question 1

Why did you move to the city?

To get a job with a good wage

Question 2

What is your job or occupation?

Shop owner

Question 3

How much do you earn in one year?

Less than 20 000 rupees	
20 000 – 50 000 rupees	✓
More than 50 000 rupees	

© UCLES 2010

Fig. 11 for Question 8

Sketch map to show location of school and airport

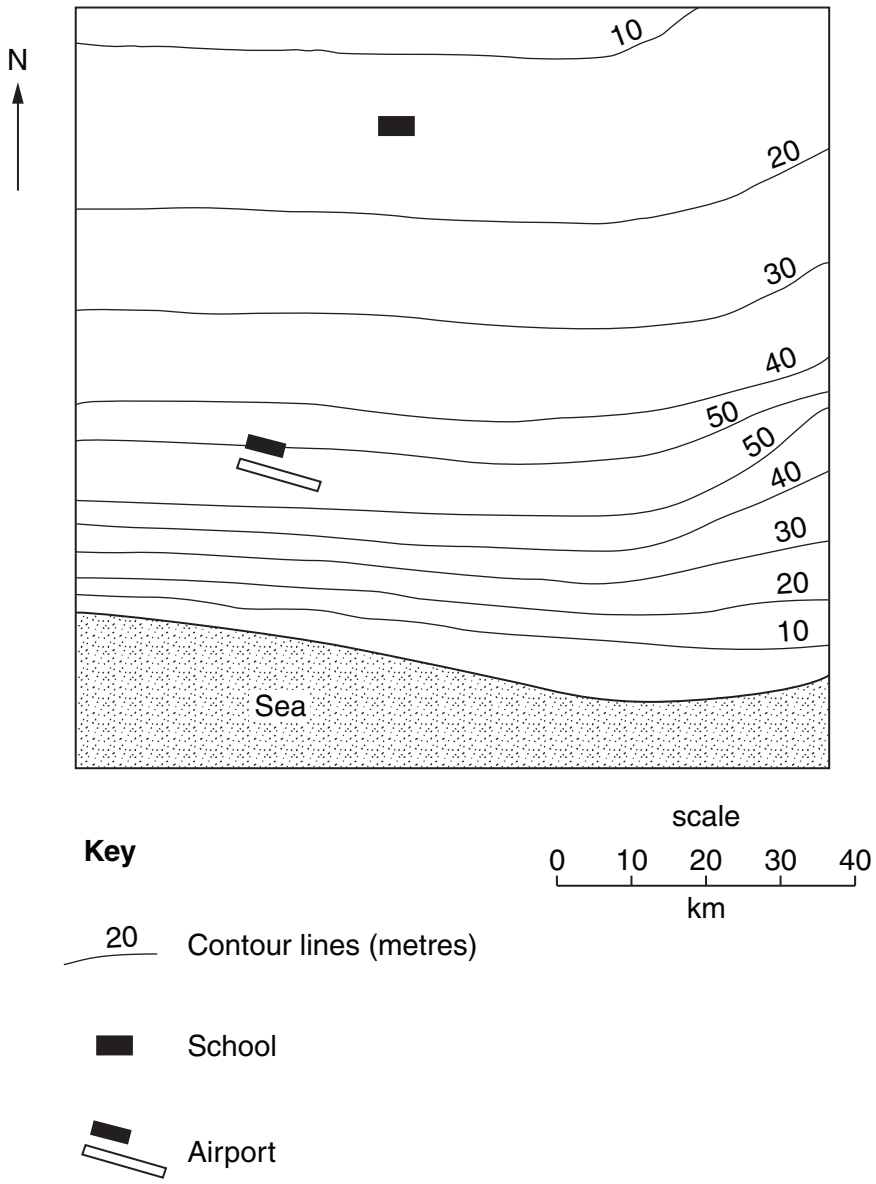

Fig. 12 for Question 8

Rain gauge

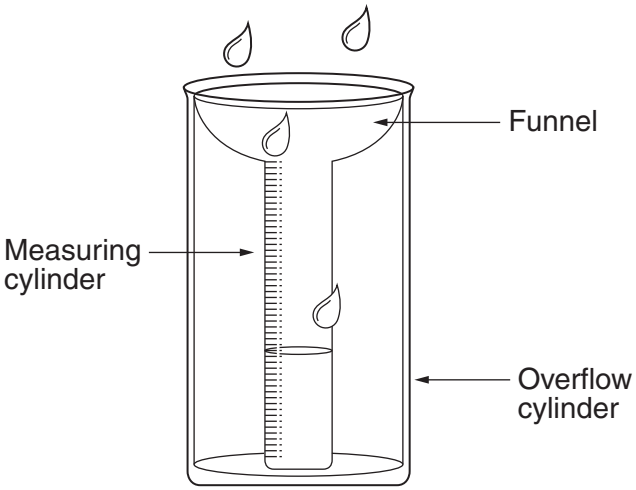

Fig. 13 for Question 8

Wind vane

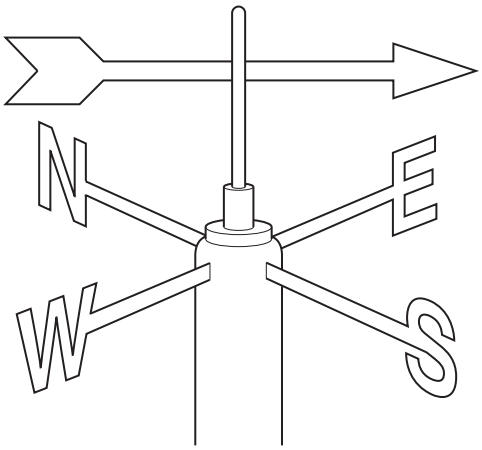

© UCLES 2010

BLANK PAGE

© UCLES 2010

BLANK PAGE

University of Cambridge International Examinations is part of the Cambridge Assessment Group. Cambridge Assessment is the brand name of University of Cambridge Local Examinations Syndicate (UCLES), which is itself a department of the University of Cambridge.

© UCLES 2010