Centre Number	Candidate Number	Name

UNIVERSITY OF CAMBRIDGE INTERNATIONAL EXAMINATIONS
General Certificate of Education Ordinary Level

GEOGRAPHY **2217/02**

Paper 2

October/ November 2004

2 hours 15 minutes

INSERT

READ THESE INSTRUCTIONS FIRST

This insert contains Photograph A for Question 5, Fig. 6 for Question 8, Fig. 7 for Question 9 and Photograph B for Question 9.

Write your Centre number, candidate number and name in the spaces provided and attach it to your answer paper/answer booklet.

This document consists of **4** printed pages.

SP (DR) S60095/4
© UCLES 2004

UNIVERSITY of CAMBRIDGE
International Examinations

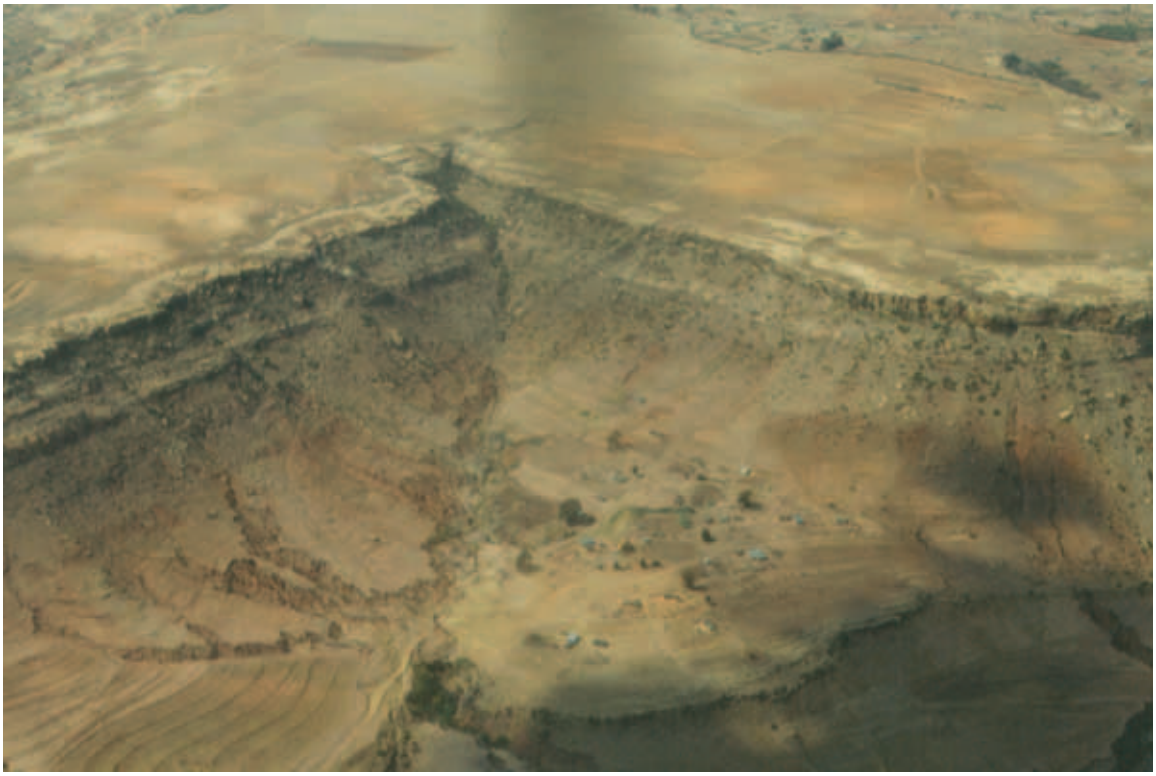

Photograph A for Question 5

© UCLES 2004

The study area of the town

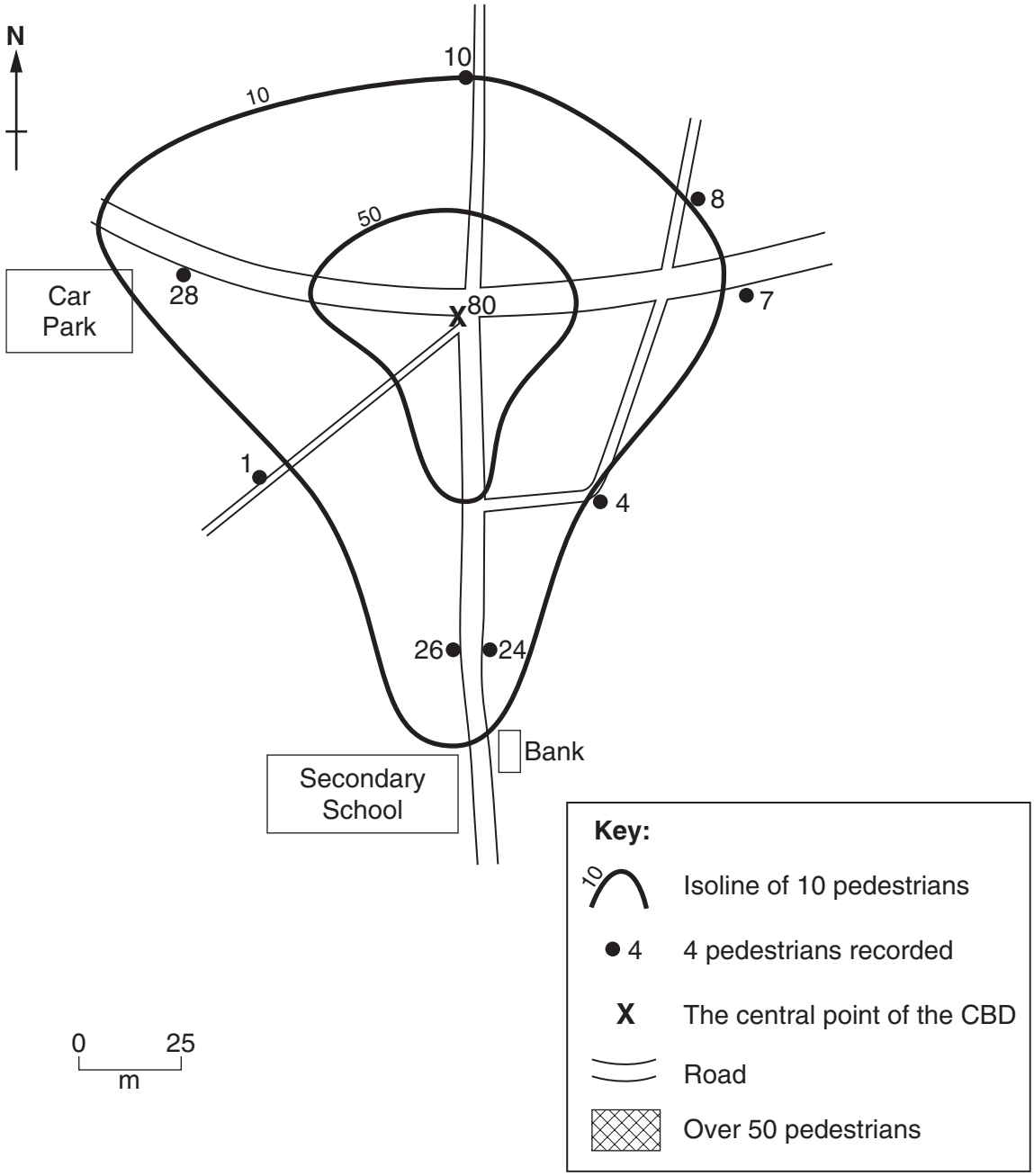

Fig. 6 for Question 8

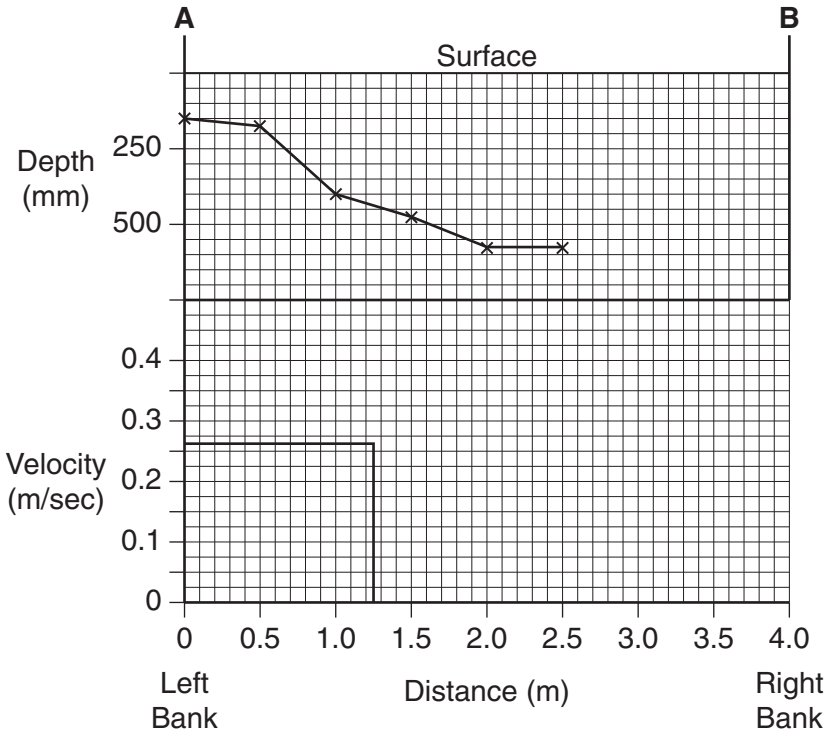

Fig. 7 for Question 9

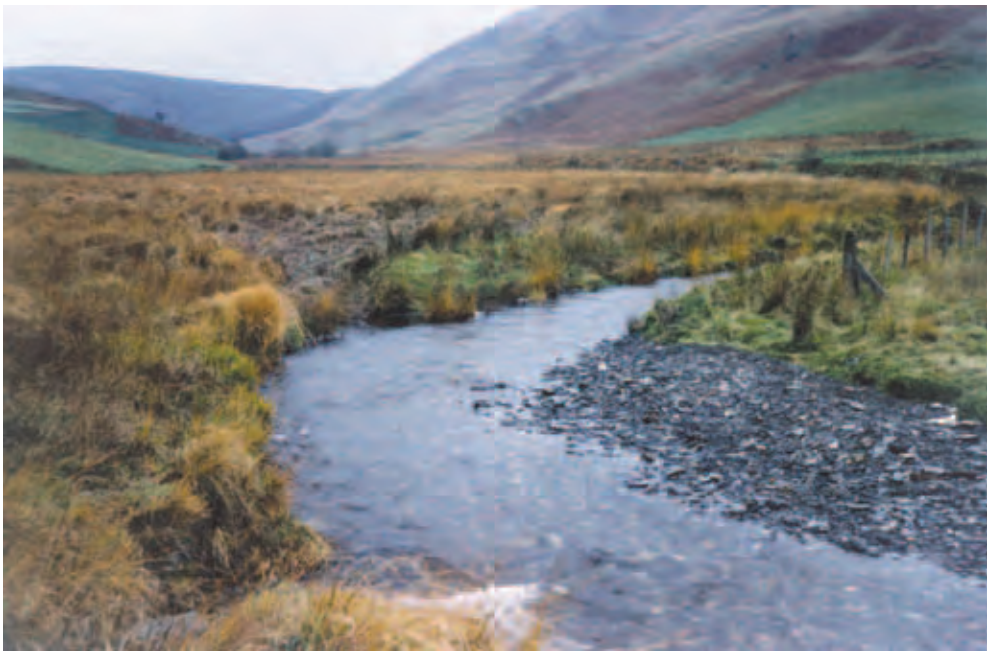

Photograph B for Question 9

University of Cambridge International Examinations is part of the University of Cambridge Local Examinations Syndicate (UCLES), which is itself a department of the University of Cambridge.

© UCLES 2004