UNIVERSITY OF CAMBRIDGE INTERNATIONAL EXAMINATIONS
International General Certificate of Secondary Education

CANDIDATE NAME	

CENTRE NUMBER						CANDIDATE NUMBER				

ADDITIONAL MATHEMATICS **0606/01**

Paper 1 **For Examination from 2013**

SPECIMEN PAPER

2 hours

Candidates answer on the Question Paper.

Additional Materials: Electronic calculator

READ THESE INSTRUCTIONS FIRST

Write your Centre number, candidate number and name on all the work you hand in.
Write in dark blue or black pen.
You may use a pencil for any diagrams or graphs.
Do not use staples, paper clips, highlighters, glue or correction fluid.

Answer **all** the questions.
Give non-exact numerical answers correct to 3 significant figures, or 1 decimal place in the case of angles in degrees, unless a different level of accuracy is specified in the question.
The use of an electronic calculator is expected, where appropriate.
You are reminded of the need for clear presentation in your answers.

At the end of the examination, fasten all your work securely together.
The number of marks is given in brackets [ ] at the end of each question or part question.
The total number of marks for this paper is 80.

This document consists of **15** printed pages and **1** blank page.

© UCLES 2012

UNIVERSITY of CAMBRIDGE International Examinations

Mathematical Formulae

1. ALGEBRA

Quadratic Equation

For the equation $ax^2 + bx + c = 0$,

$$x = \frac{-b \pm \sqrt{b^2 - 4ac}}{2a}.$$

Binomial Theorem

$$(a+b)^n = a^n + \binom{n}{1} a^{n-1} b + \binom{n}{2} a^{n-2} b^2 + \ldots + \binom{n}{r} a^{n-r} b^r + \ldots + b^n,$$

where n is a positive integer and $\binom{n}{r} = \frac{n!}{(n-r)!r!}$.

2. TRIGONOMETRY

Identities

$$\sin^2 A + \cos^2 A = 1.$$

$$\sec^2 A = 1 + \tan^2 A.$$

$$\operatorname{cosec}^2 A = 1 + \cot^2 A.$$

Formulae for ΔABC

$$\frac{a}{\sin A} = \frac{b}{\sin B} = \frac{c}{\sin C}.$$

$$a^2 = b^2 + c^2 - 2bc \cos A.$$

$$\Delta = \tfrac{1}{2} bc \sin A.$$

For Examiner's Use

1 Shade the region corresponding to the set given below each Venn diagram.

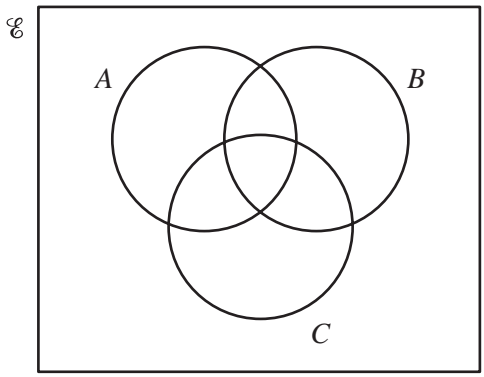

$A \cup (B \cap C)$

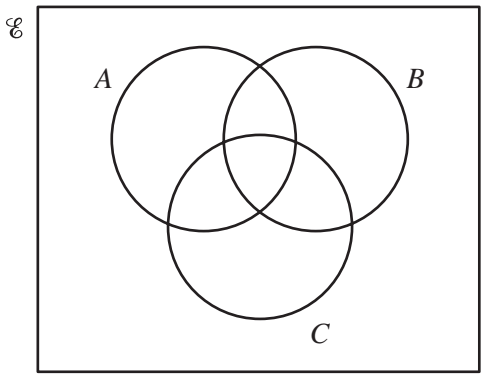

$A \cap (B \cup C)$

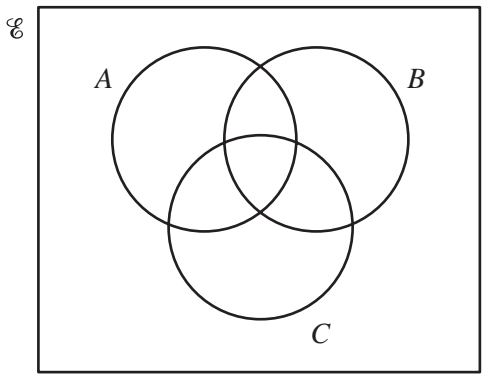

$(A \cup B \cup C)'$ [3]

---

2 Find the set of values of x for which $(2x + 1)^2 > 8x + 9$. [4]

---

3 Prove that $\dfrac{\sin A}{1+\cos A}+\dfrac{1+\cos A}{\sin A}\equiv 2\operatorname{cosec}A$. [4]

For Examiner's Use

For Examiner's Use

4 A function f is such that $f(x) = ax^3 + bx^2 + 3x + 4$. When $f(x)$ is divided by $x - 1$, the remainder is 3. When $f(x)$ is divided by $2x + 1$, the remainder is 6. Find the value of a and of b. [5]

5 **(i)** Solve the equation $2t = 9 + \frac{5}{t}$. [3]

(ii) Hence, or otherwise, solve the equation $2x^{\frac{1}{2}} = 9 + 5x^{-\frac{1}{2}}$. [3]

For Examiner's Use

6 Given that $\mathbf{a} = 5\mathbf{i} - 12\mathbf{j}$ and that $\mathbf{b} = p\mathbf{i} + \mathbf{j}$, find

(i) the unit vector in the direction of $\mathbf{a}$, [2]

(ii) the values of the constants p and q such that $q\mathbf{a} + \mathbf{b} = 19\mathbf{i} - 23\mathbf{j}$. [3]

© UCLES 2012

For Examiner's Use

7 **(i)** Express $4x^2 - 12x + 3$ in the form $(ax + b)^2 + c$, where a, b and c are constants and $a > 0$. [3]

(ii) Hence, or otherwise, find the coordinates of the stationary point of the curve $y = 4x^2 - 12x + 3$. [2]

(iii) Given that $f(x) = 4x^2 - 12x + 3$, write down the range of f. [1]

For Examiner's Use

8 A curve is such that $\frac{d^2y}{dx^2} = 4e^{-2x}$. Given that $\frac{dy}{dx} = 3$ when $x = 0$ and that the curve passes through the point $(2, e^{-4})$, find the equation of the curve. [6]

9 **(i)** Find, in ascending powers of x, the first 3 terms in the expansion of $(2 - 3x)^5$. [3]

For Examiner's Use

The first 3 terms in the expansion of $(a + bx)(2 - 3x)^5$ in ascending powers of x are $64 - 192x + cx^2$.

(ii) Find the value of a, of b and of c. [5]

For Examiner's Use

10 **(a)** Functions f and g are defined, for $x \in \mathbb{R}$, by

$$f(x) = 3 - x,$$
$$g(x) = \frac{x}{x+2}, \quad \text{where } x \neq 2.$$

(i) Find $fg(x)$. [2]

(ii) Hence find the value of x for which $fg(x) = 10$. [2]

(b) A function h is defined, for $x \in \mathbb{R}$, by $h(x) = 4 + \ln x$, where $x > 1$.

(i) Find the range of h. [1]

(ii) Find the value of $h^{-1}(9)$. [2]

(iii) On the same axes, sketch the graphs of $y = \mathrm{h}(x)$ and $y = \mathrm{h}^{-1}(x)$. [3]

For Examiner's Use

11 Solve the following equations.

For Examiner's Use

(i) $\tan 2x - 3\cot 2x$, for $0° < x < 180°$ [4]

(ii) $\operatorname{cosec} y = 1 - 2\cot^2 y$, for $0° \leqslant y \leqslant 360°$ [5]

(iii) $\sec(z + \frac{\pi}{2}) = -2$, for $0 < z < \pi$ radians. [3]

For Examiner's Use

For Examiner's Use

12 A curve has equation $y = \dfrac{x^2}{x+1}$.

(i) Find the coordinates of the stationary points of the curve. [5]

The normal to the curve at the point where $x = 1$ meets the x-axis at M. The tangent to the curve at the point where $x = -2$ meets the y-axis at N.

For Examiner's Use

(ii) Find the area of the triangle MNO, where O is the origin. [6]

© UCLES 2012

BLANK PAGE

Permission to reproduce items where third-party owned material protected by copyright is included has been sought and cleared where possible. Every reasonable effort has been made by the publisher (UCLES) to trace copyright holders, but if any items requiring clearance have unwittingly been included, the publisher will be pleased to make amends at the earliest possible opportunity.

University of Cambridge International Examinations is part of the Cambridge Assessment Group. Cambridge Assessment is the brand name of University of Cambridge Local Examinations Syndicate (UCLES), which is itself a department of the University of Cambridge.

© UCLES 2012