www.gceguide.com

UNIVERSITY OF CAMBRIDGE INTERNATIONAL EXAMINATIONS
General Certificate of Education Advanced Subsidiary Level and Advanced Level

GEOGRAPHY **9696/11**

Paper 1 Core Geography **May/June 2013**

INSERT

3 hours

READ THESE INSTRUCTIONS FIRST

This Insert contains all the Figures and the Table referred to in the questions.

Question 5 Fig. 5a Content removed due to copyright restrictions.

This document consists of **8** printed pages.

DC (SJF/CGW) 64263/3
© UCLES 2013

UNIVERSITY of CAMBRIDGE
International Examinations

[Turn over

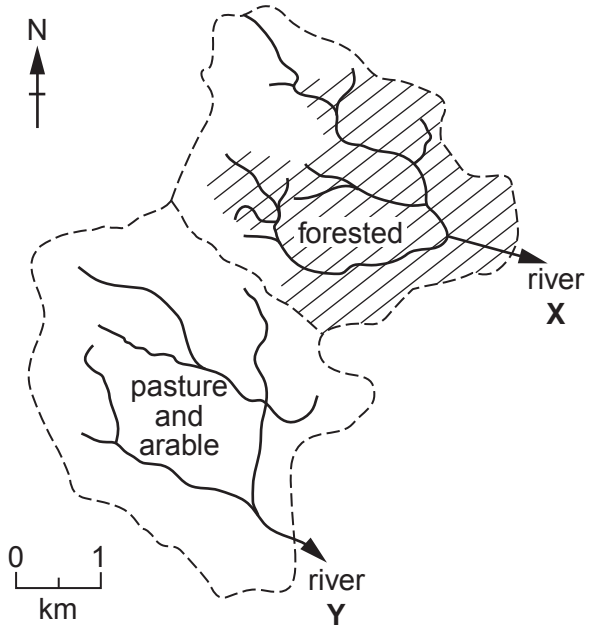

Fig. 1A for Question 1

Two river catchments

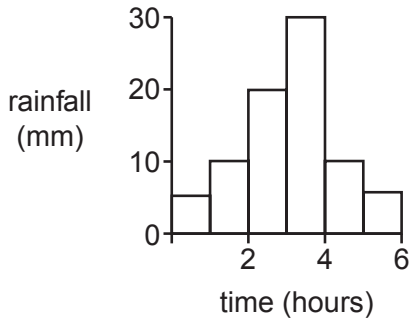

Fig. 1B for Question 1

Rainfall event

© UCLES 2013

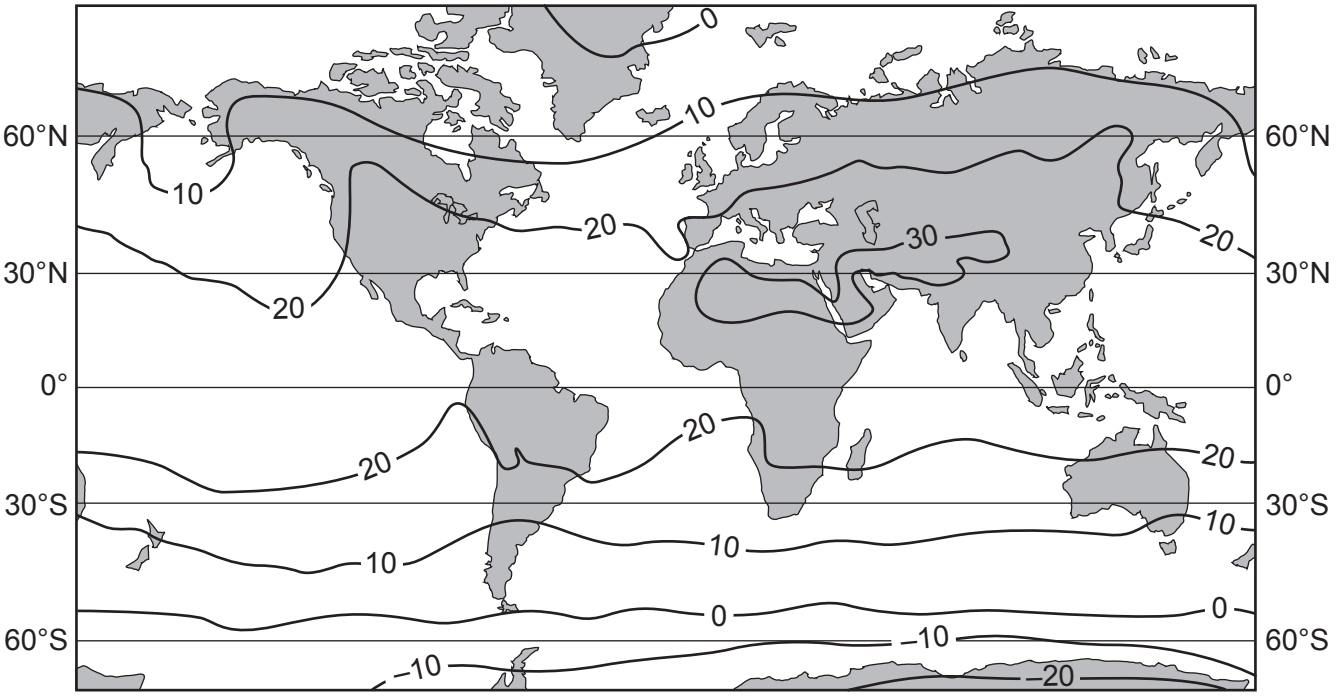

Fig. 2 for Question 2

Mean (average) temperatures (°C) in July

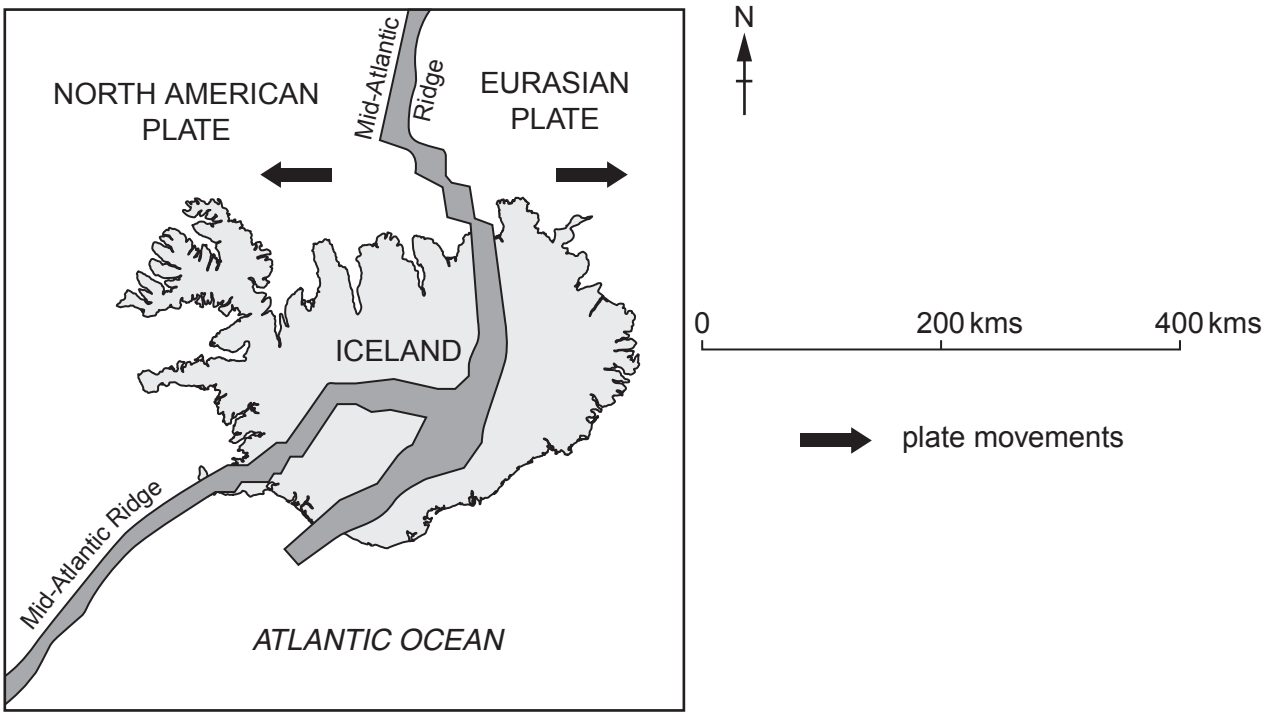

Fig. 3 for Question 3

A plate boundary

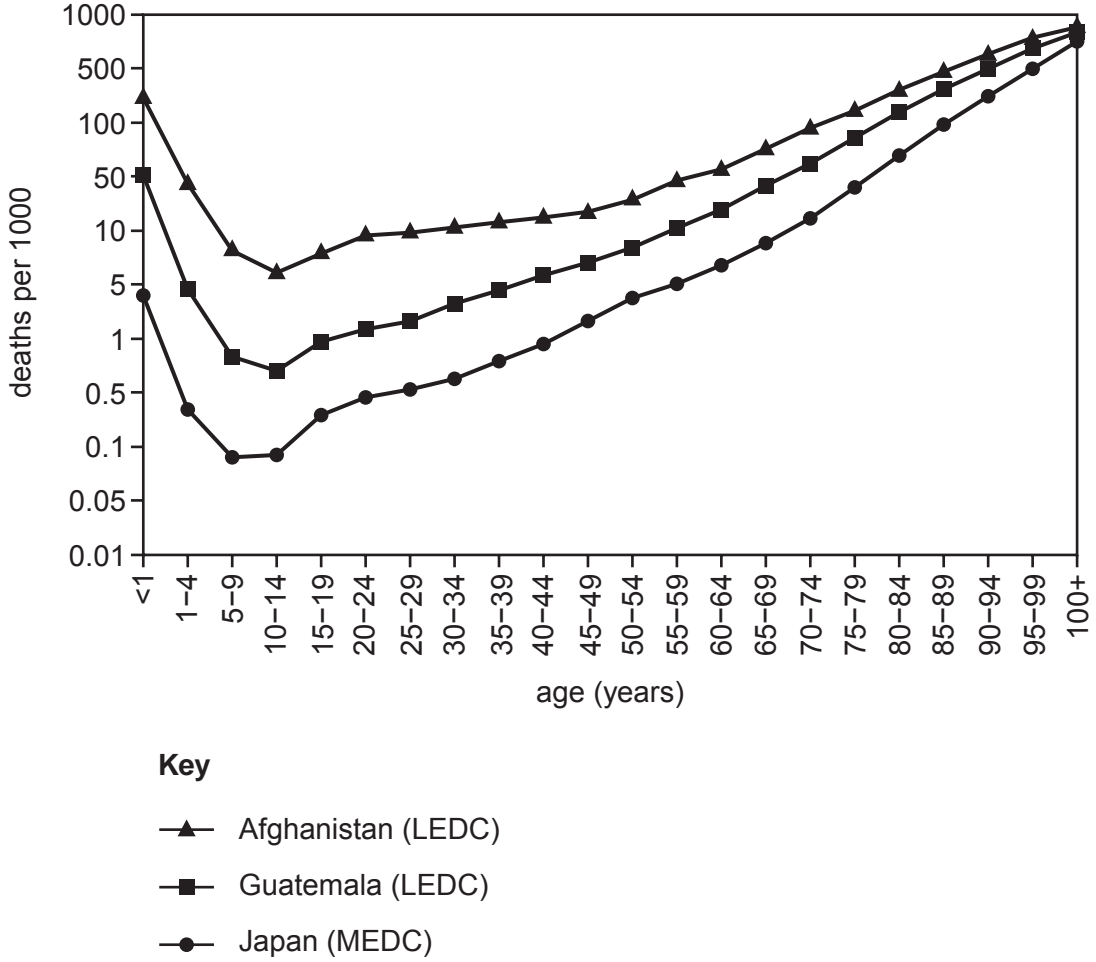

Fig. 4 for Question 4

Age-specific death rates for three countries, 2004

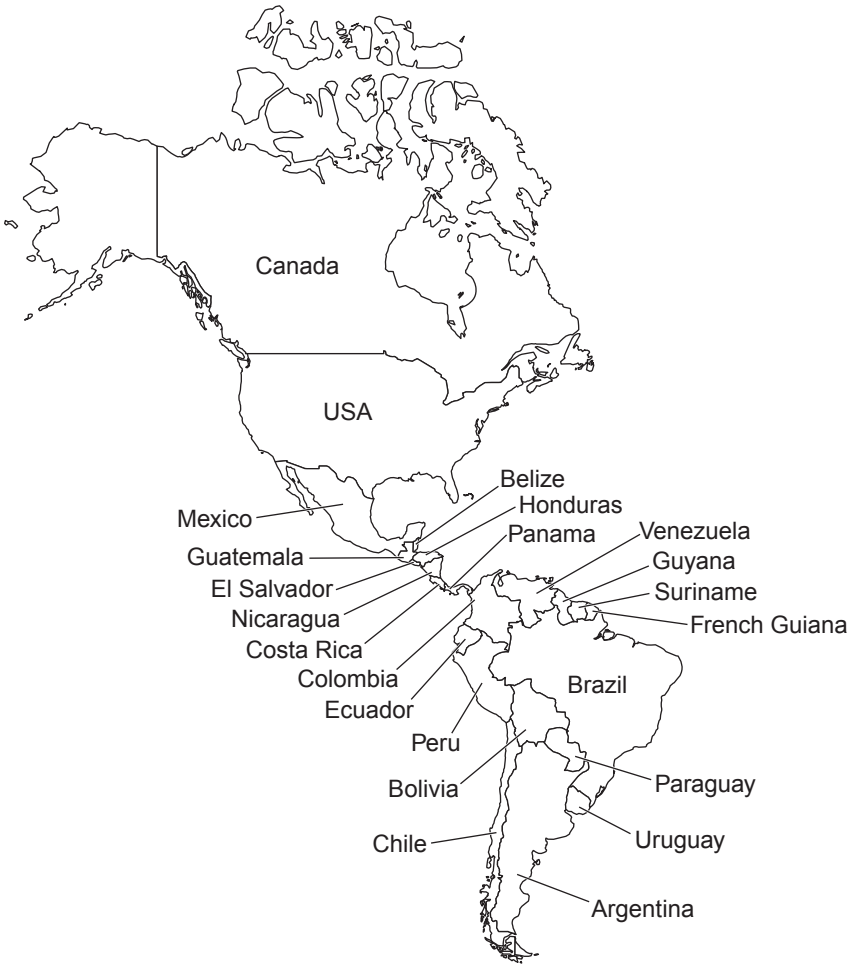

Fig. 5B for Question 5

The countries of North and South America

Table 1 for Question 6

City development index (CDI), 2008

Cities in	CDI	City housing	City infrastructure	City waste	City health	City education
Latin America and the Caribbean	66.3	62.9	70.4	39.5	82.7	75.7
Africa	42.9	49.7	36.2	26.0	50.4	52.0
Asia-Pacific	65.4	62.9	67.8	44.4	78.3	73.4
MEDCs	96.2	90.6	99.2	100.0	94.3	97.1

CDI is the UN Settlement Program's indicator of the development of cities. It is an average of the scores for the five components shown. A score of 100 indicates that a city is highly developed.

Permission to reproduce items where third-party owned material protected by copyright is included has been sought and cleared where possible. Every reasonable effort has been made by the publisher (UCLES) to trace copyright holders, but if any items requiring clearance have unwittingly been included, the publisher will be pleased to make amends at the earliest possible opportunity.

University of Cambridge International Examinations is part of the Cambridge Assessment Group. Cambridge Assessment is the brand name of University of Cambridge Local Examinations Syndicate (UCLES), which is itself a department of the University of Cambridge.

© UCLES 2013