UNIVERSITY OF CAMBRIDGE INTERNATIONAL EXAMINATIONS
General Certificate of Education
Advanced Subsidiary Level and Advanced Level

**GEOGRAPHY** **9696/01**

Paper 1 Core Geography

October/November 2004

**3 hours**

INSERT

**READ THESE INSTRUCTIONS FIRST**

This insert contains all the Figures referred to in the questions.
If you answer Question 9 detach Fig. 6 from this Insert and attach it to your answer booklet/answer paper.

This document consists of **7** printed pages and **1** blank page.

SP (DR) S60877/3
© UCLES 2004

UNIVERSITY of CAMBRIDGE
International Examinations

**[Turn over**

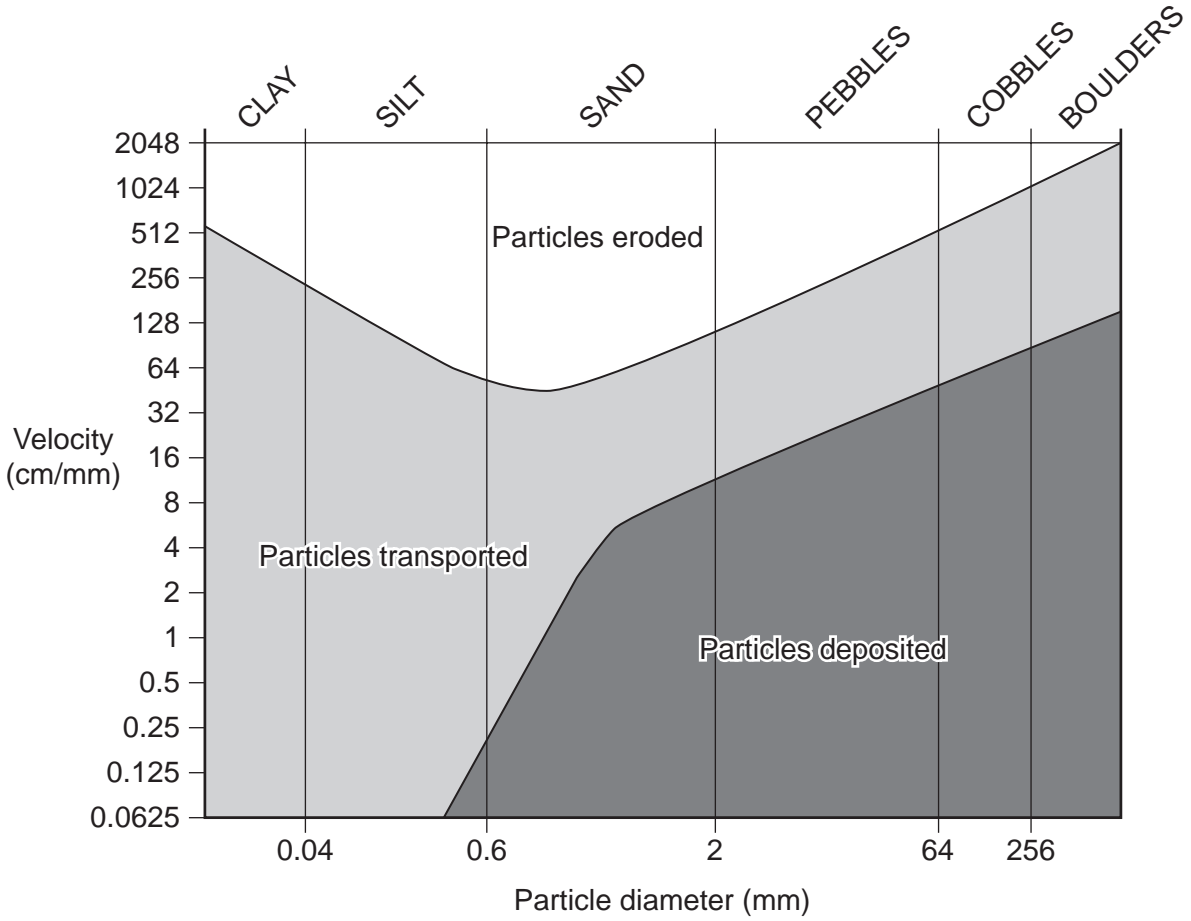

**Fig.1 for Question 1**

© UCLES 2004

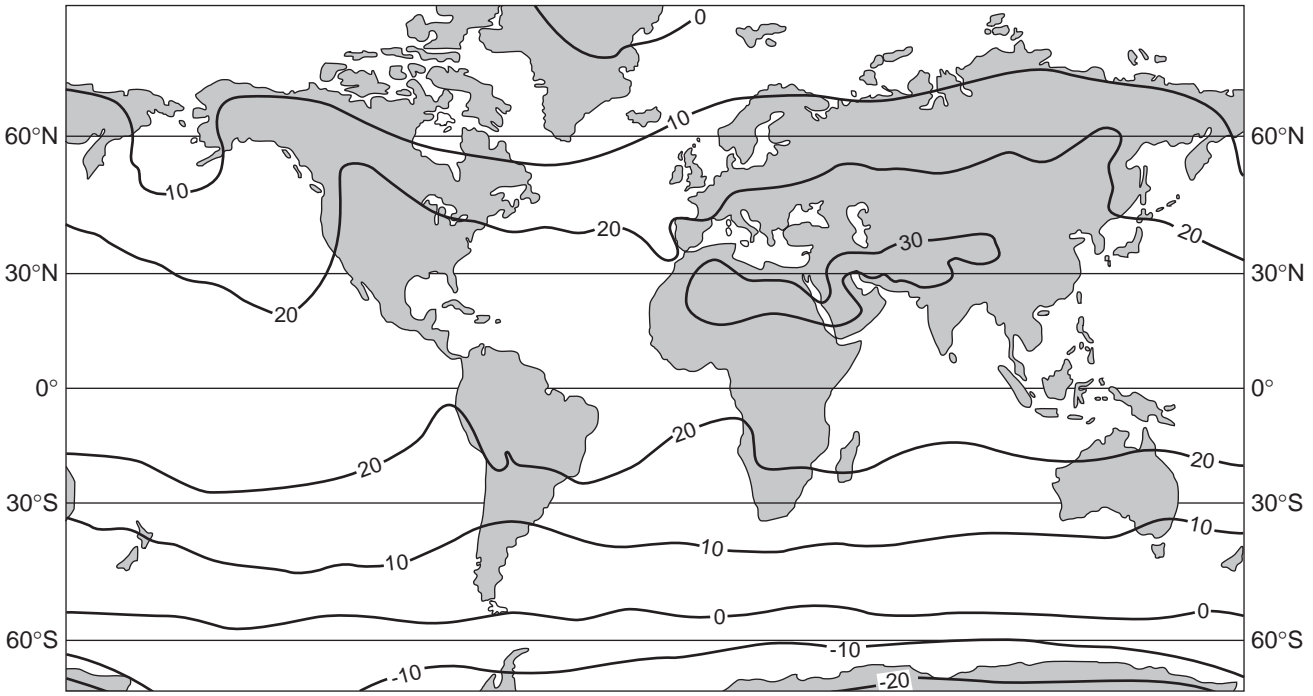

**Fig. 2 for Question 2**

**Mean (average) temperatures (°C) in July**

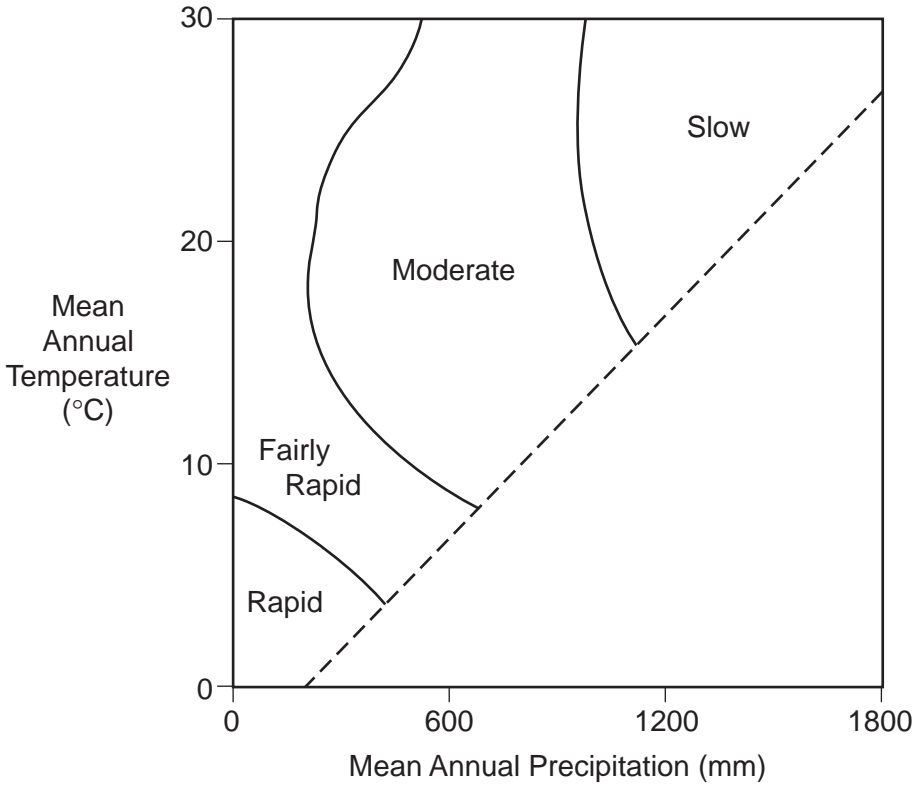

**Fig. 3 for Question 3**

**Average rate of physical weathering in relation to average annual precipitation and temperature**

© UCLES 2004

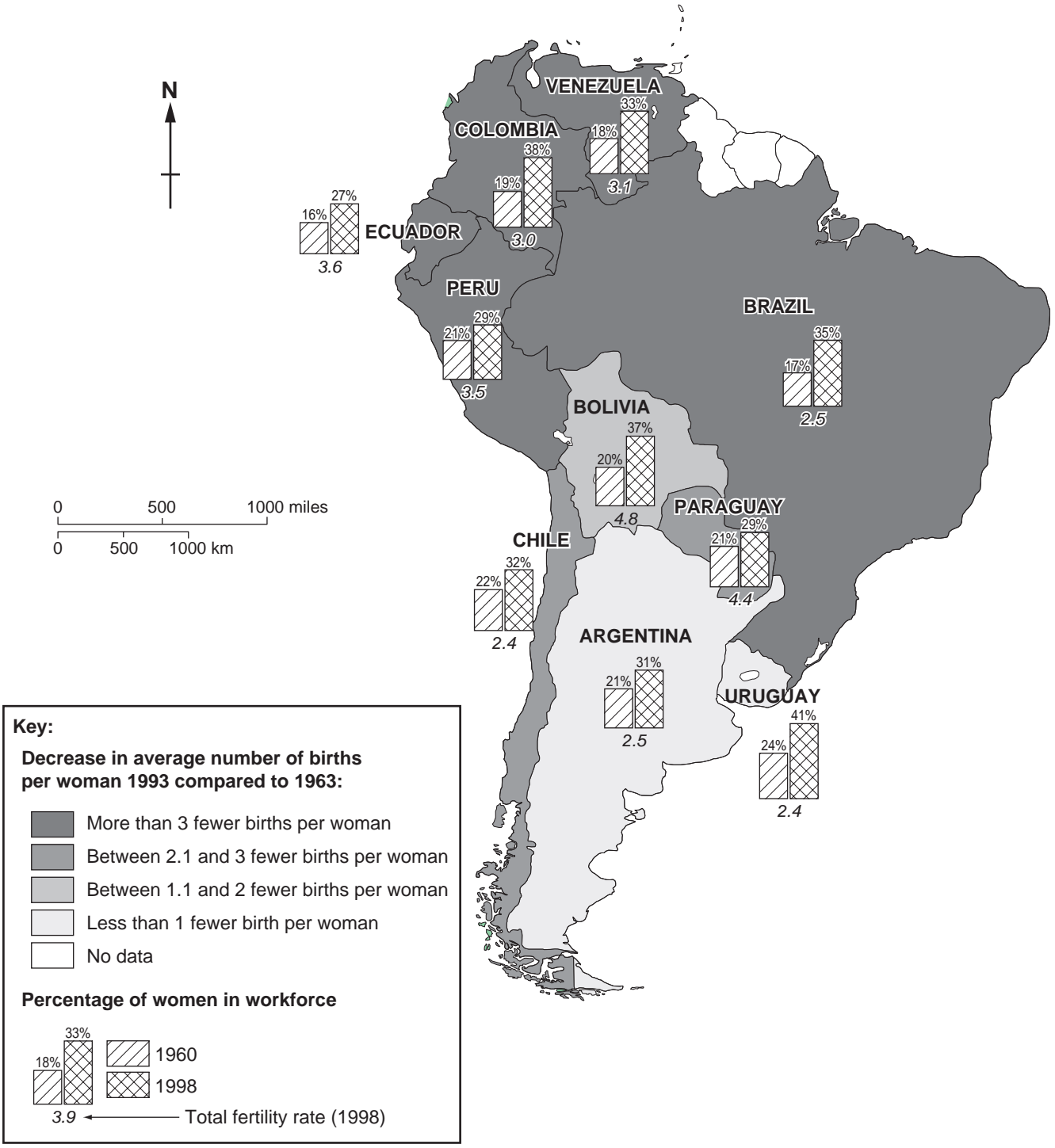

**Fig. 4 for Question 4**

**Changing fertility and percentages of women in the work force in South America**

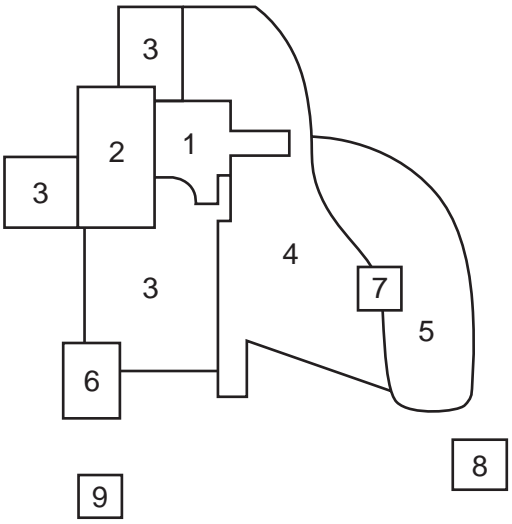

**Fig. 5 for Question 5**

**The multiple nuclei model of urban structure**

**Key:**

1 Central business district
2 Wholesale light manufacturing
3 Low income residential
4 Medium income residential
5 High income residential
6 Heavy manufacturing
7 Outlying business district
8 Residential suburb
9 Industrial suburb

© UCLES 2004

| Centre Number | Candidate Number | Name |
|---|---|---|
| | | |

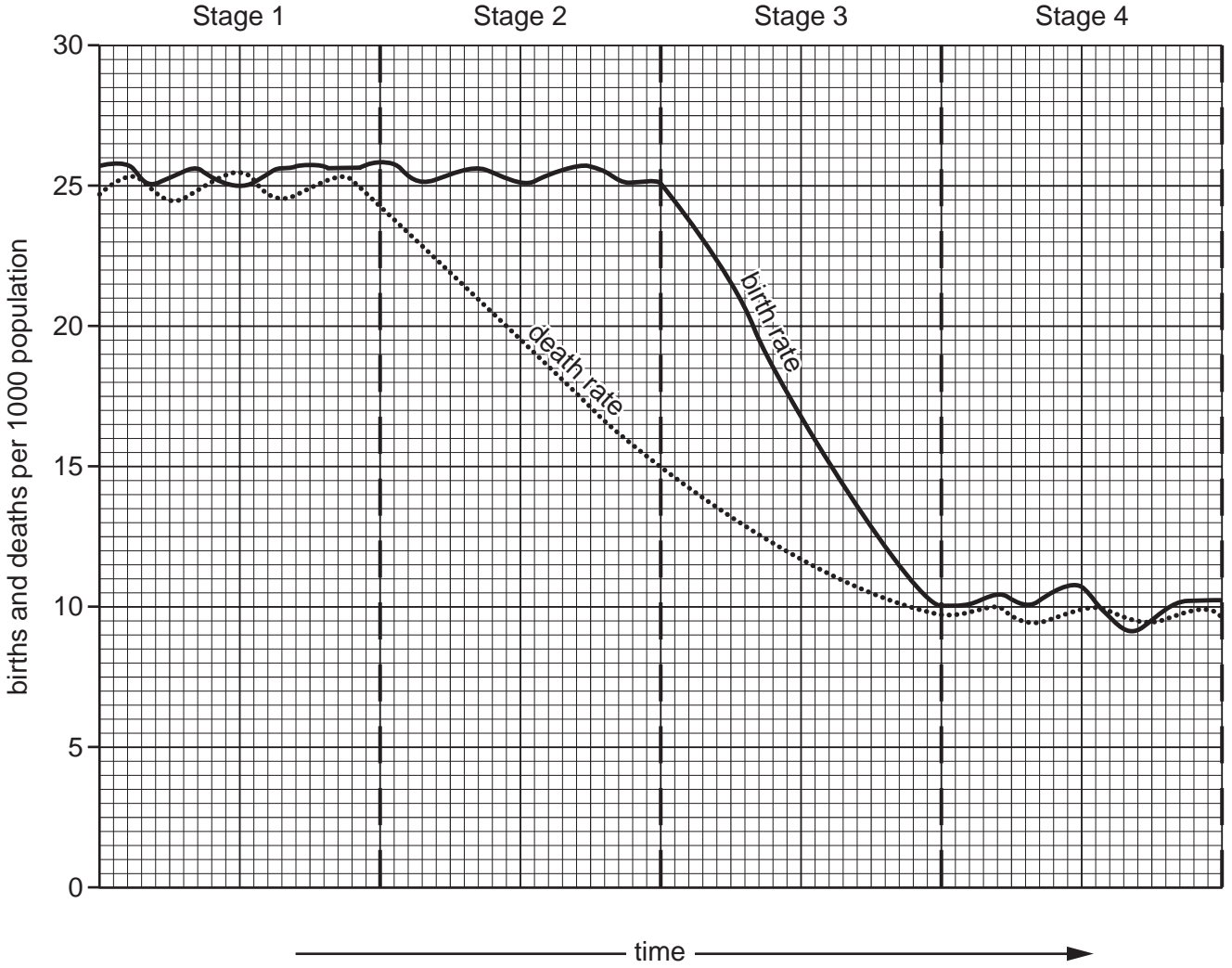

**Fig. 6 for Question 9**

**The demographic transition model**

**BLANK PAGE**

University of Cambridge International Examinations is part of the University of Cambridge Local Examinations Syndicate (UCLES), which is itself a department of the University of Cambridge.